Information Retrieval

Exercise – Winter term 2024/2025

tim.hagen@uni-kassel.de

© Merker/Hagen/Potthast/Stein 2024

Agenda

1. Project Status
2. Architecture of a Search Engine
3. Pooling
4. Measures
5. Assignment

© Merker/Hagen/Potthast/Stein 2024

Project Status

Each team, shortly give us a summary of
how you perceived the annotation process.

© Merker/Hagen/Potthast/Stein 2024

Project Status

Each team, shortly give us a summary of
how you perceived the annotation process.

What was the most difficult part?
What have you learned?

© Merker/Hagen/Potthast/Stein 2024

Architecture of a Search Engine

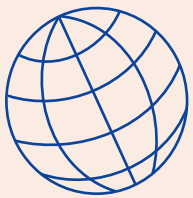

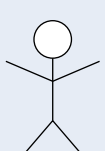

Karaoke Version

© Merker/Hagen/Potthast/Stein 2024

Architecture of a Search Engine

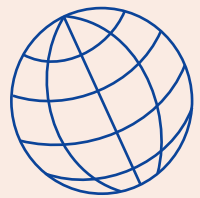

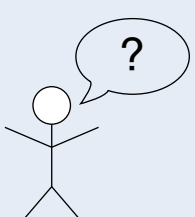

Karaoke Version

© Merker/Hagen/Potthast/Stein 2024

Architecture of a Search Engine

Karaoke Version

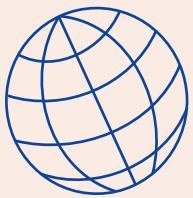

Indexing

Storage

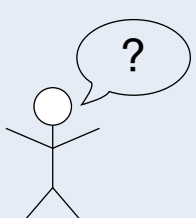

Retrieval

© Merker/Hagen/Potthast/Stein 2024

Architecture of a Search Engine

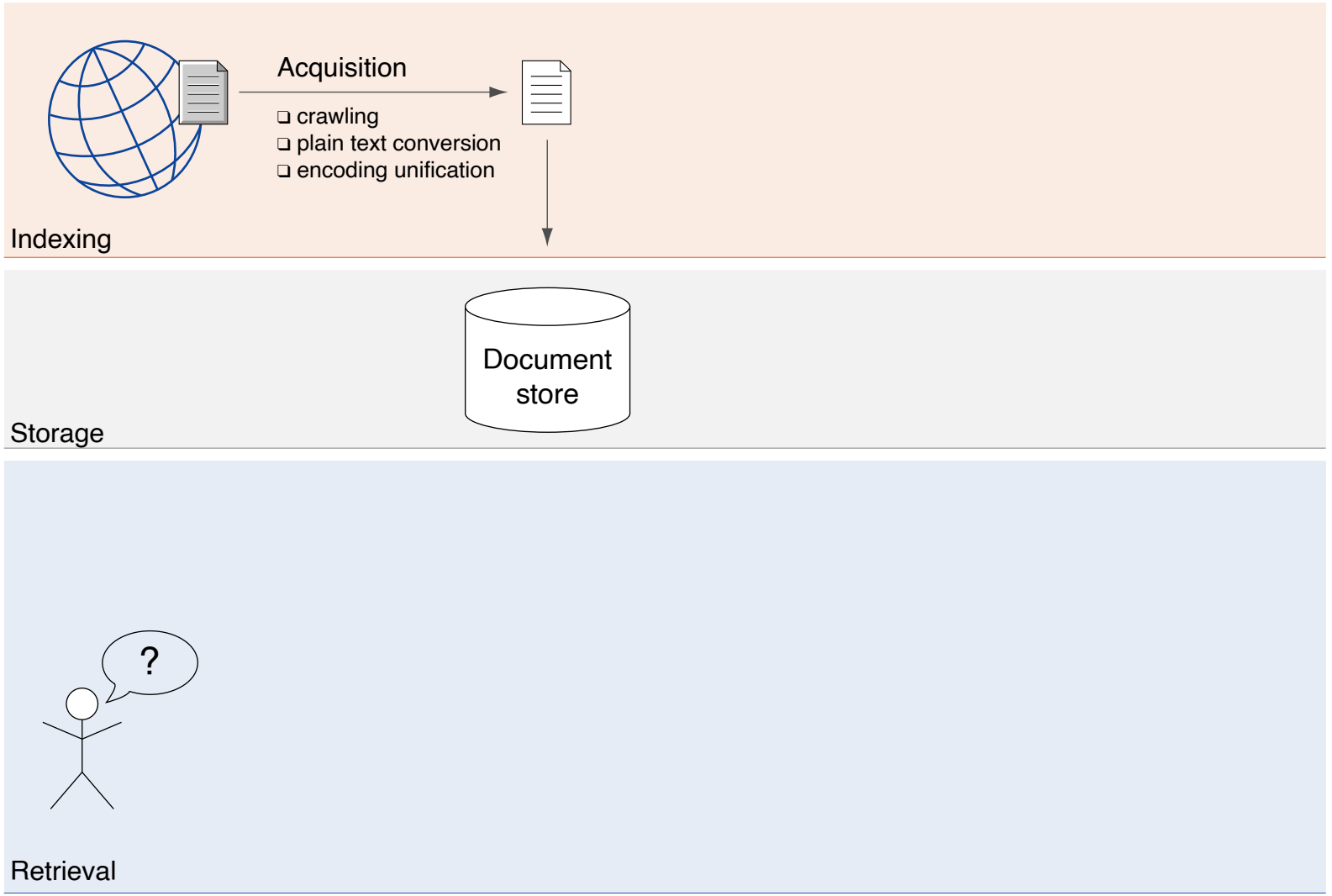

Karaoke Version

© Merker/Hagen/Potthast/Stein 2024

Architecture of a Search Engine

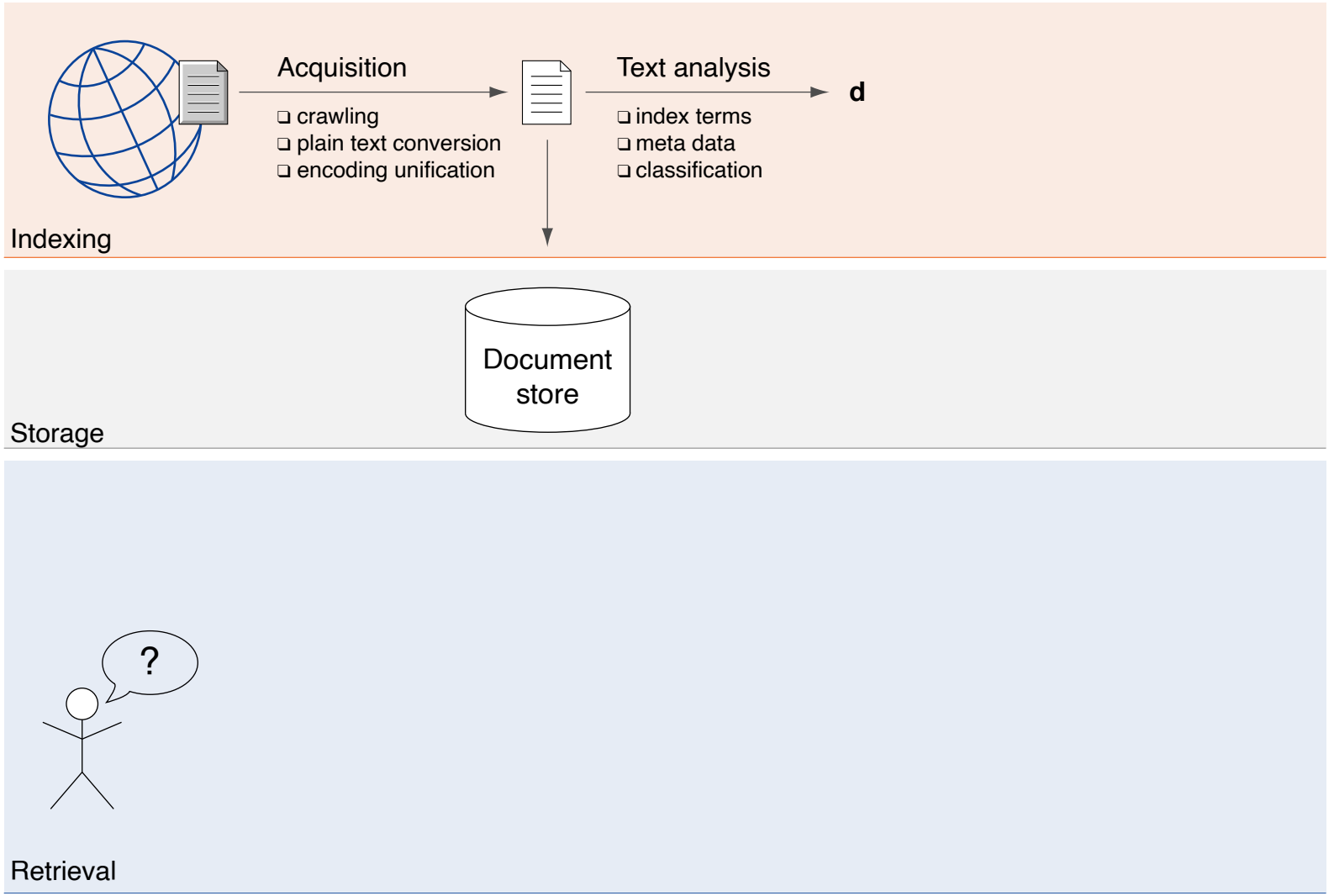

Karaoke Version

© Merker/Hagen/Potthast/Stein 2024

Architecture of a Search Engine

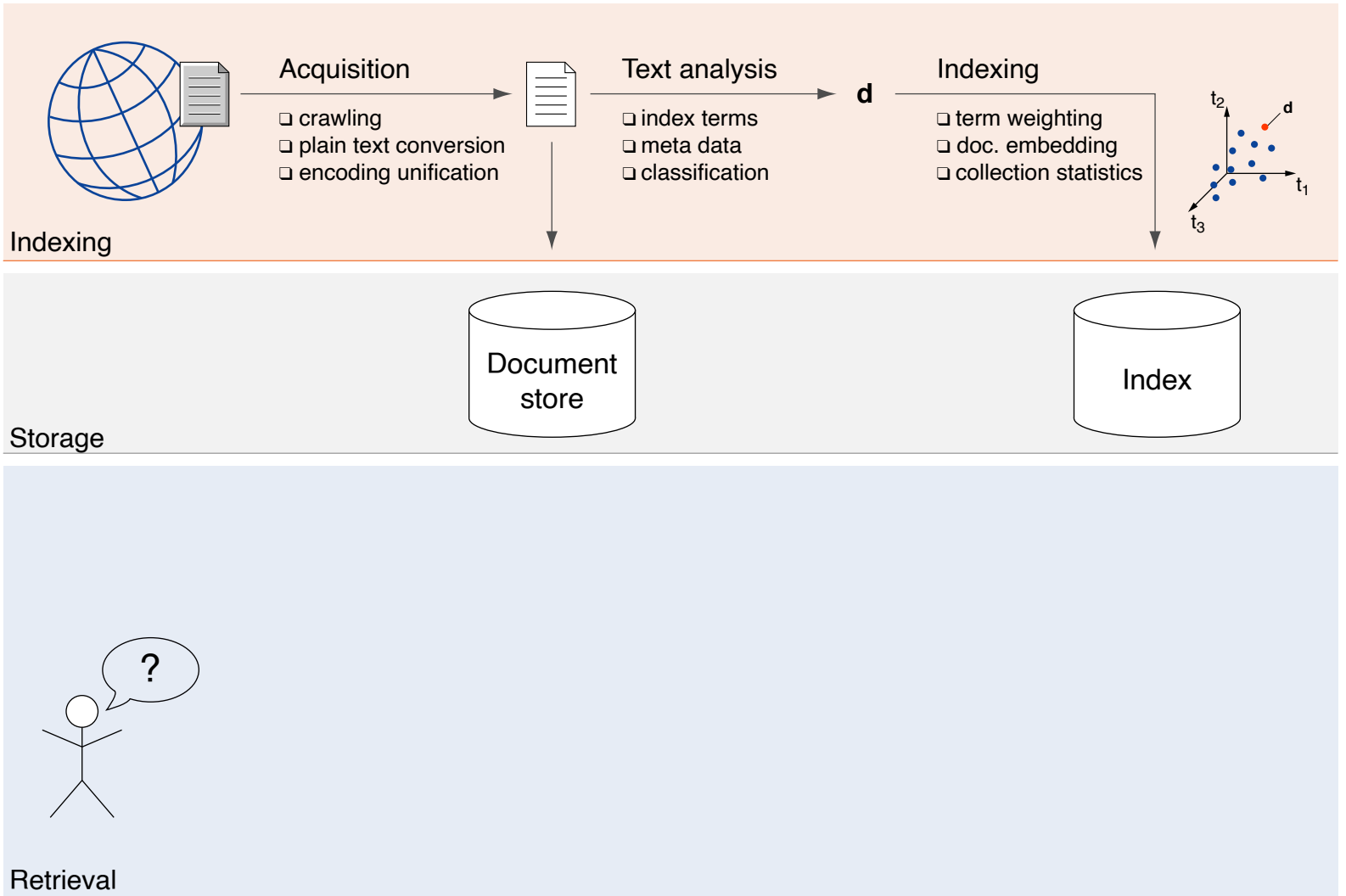

Karaoke Version

© Merker/Hagen/Potthast/Stein 2024

Architecture of a Search Engine

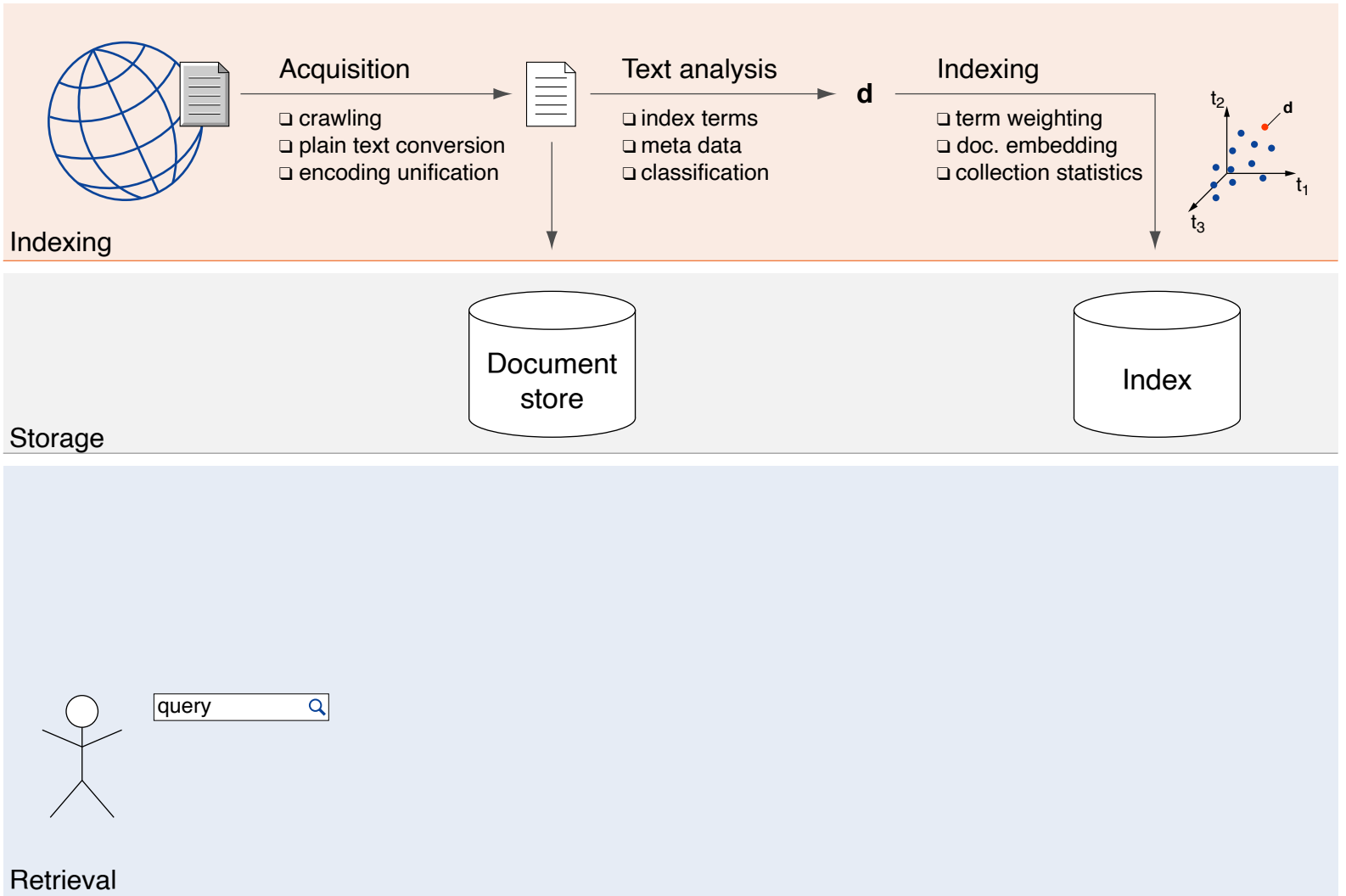

Karaoke Version

© Merker/Hagen/Potthast/Stein 2024

Architecture of a Search Engine

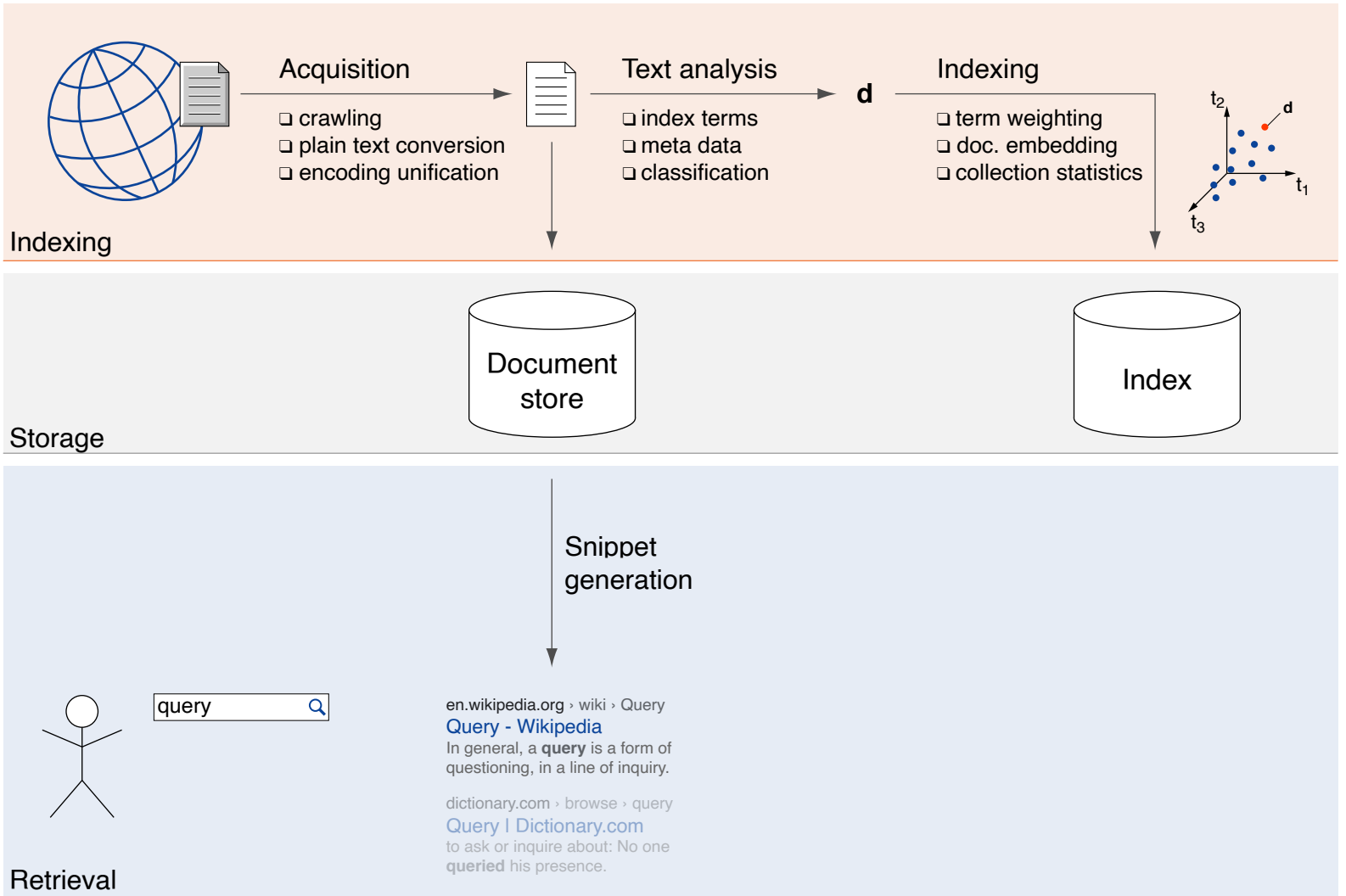

Karaoke Version

© Merker/Hagen/Potthast/Stein 2024

Architecture of a Search Engine

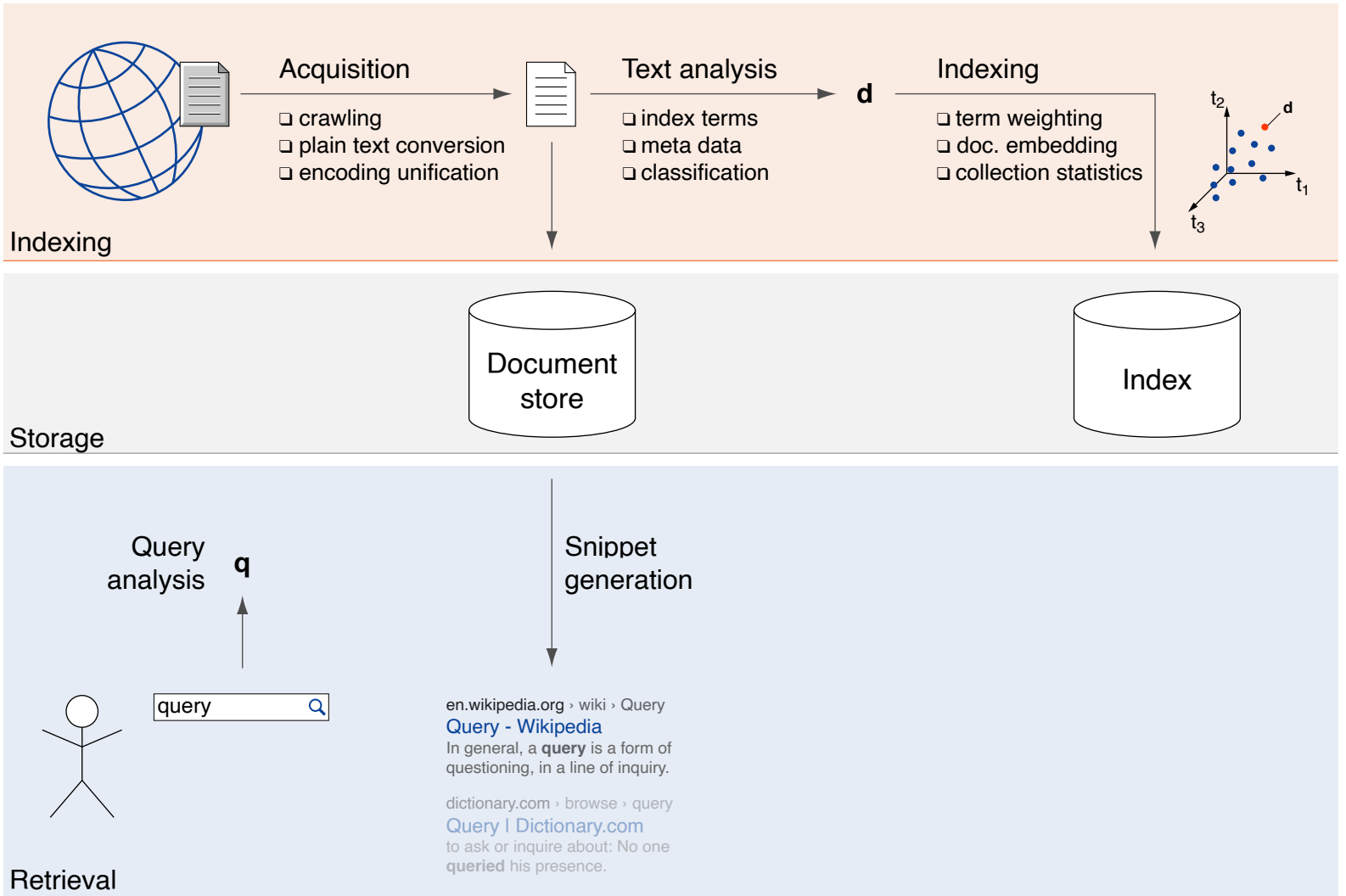

Karaoke Version

© Merker/Hagen/Potthast/Stein 2024

Architecture of a Search Engine

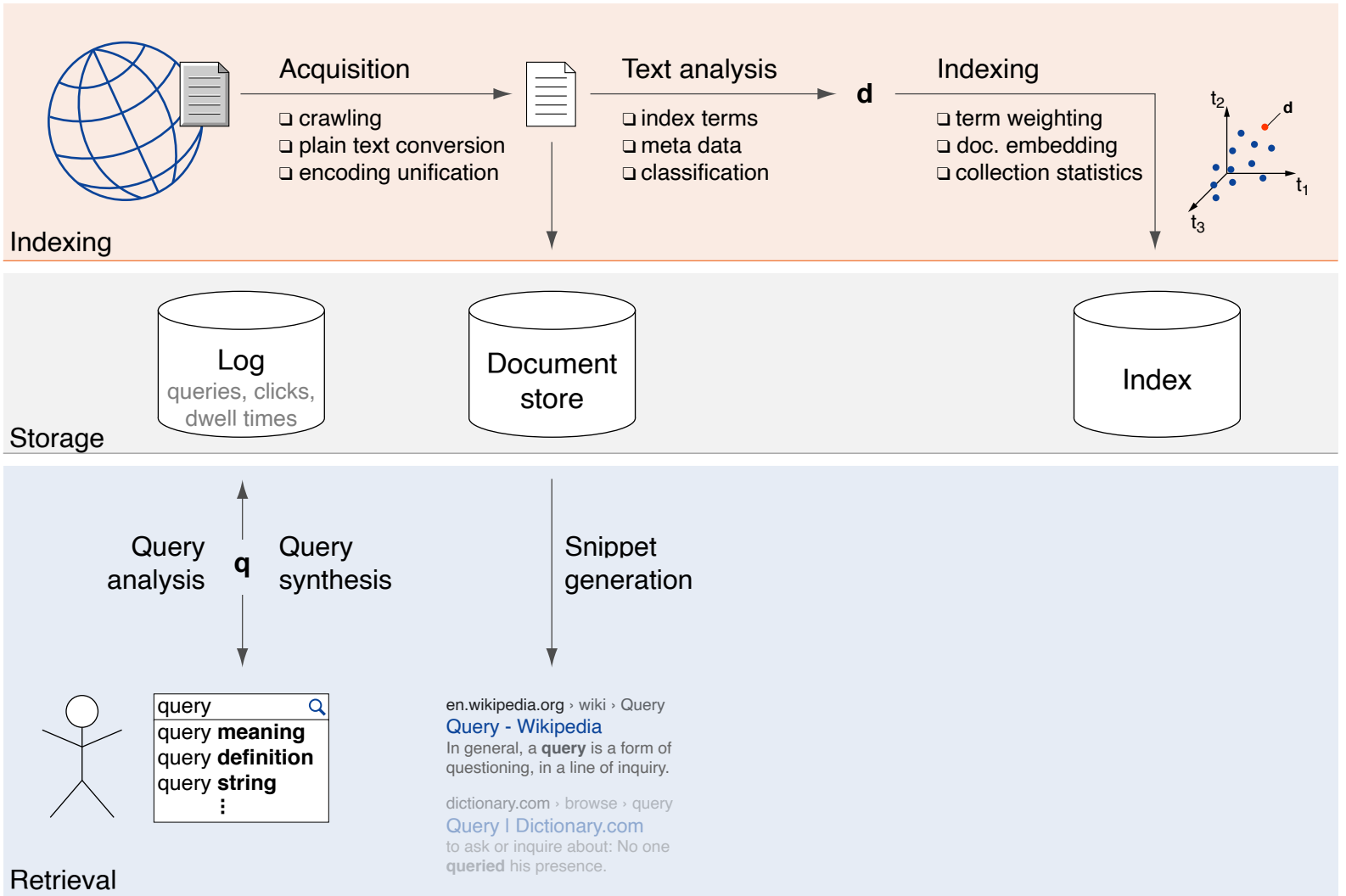

Karaoke Version

© Merker/Hagen/Potthast/Stein 2024

Architecture of a Search Engine

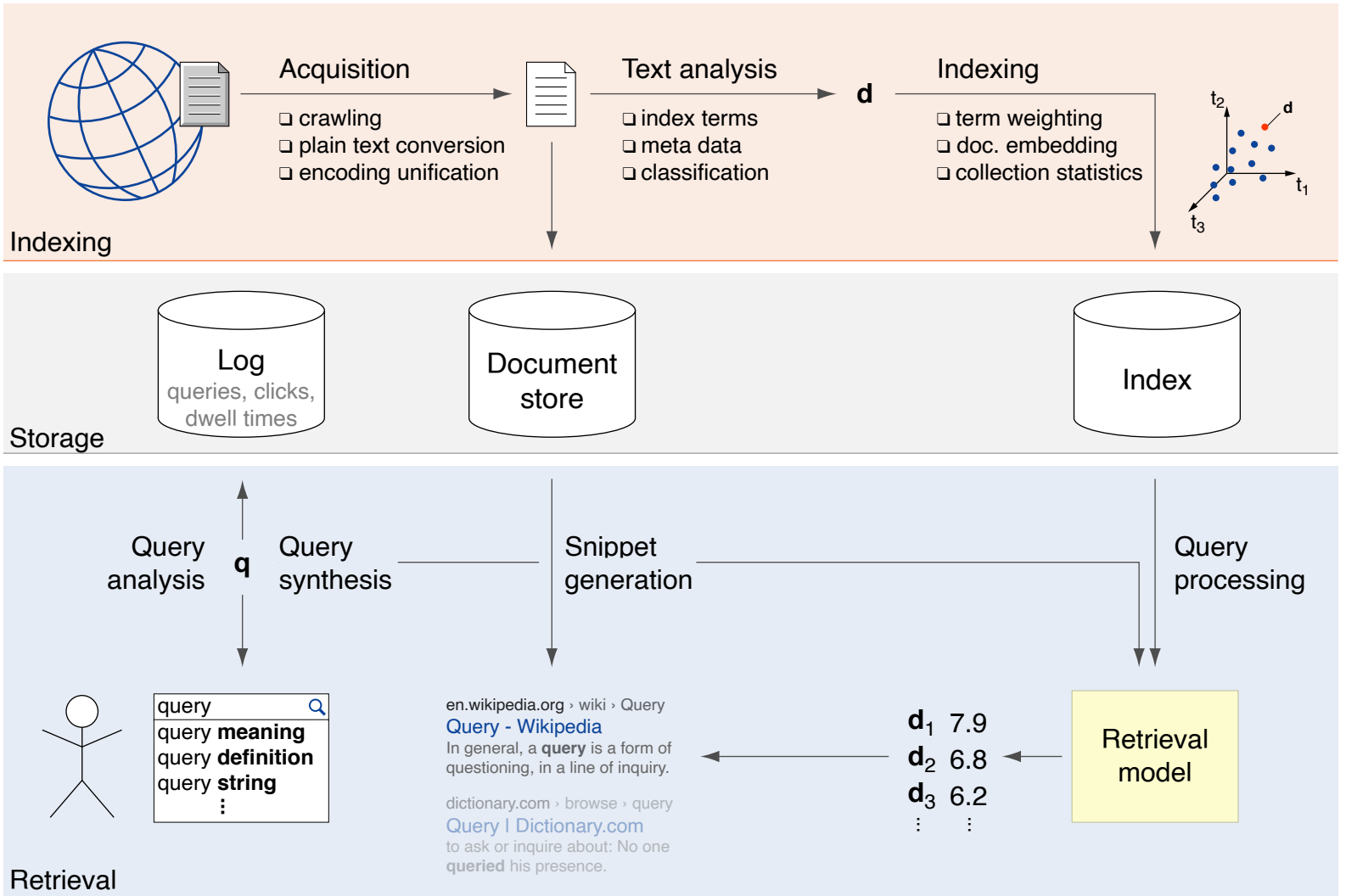

Karaoke Version

© Merker/Hagen/Potthast/Stein 2024

Architecture of a Search Engine

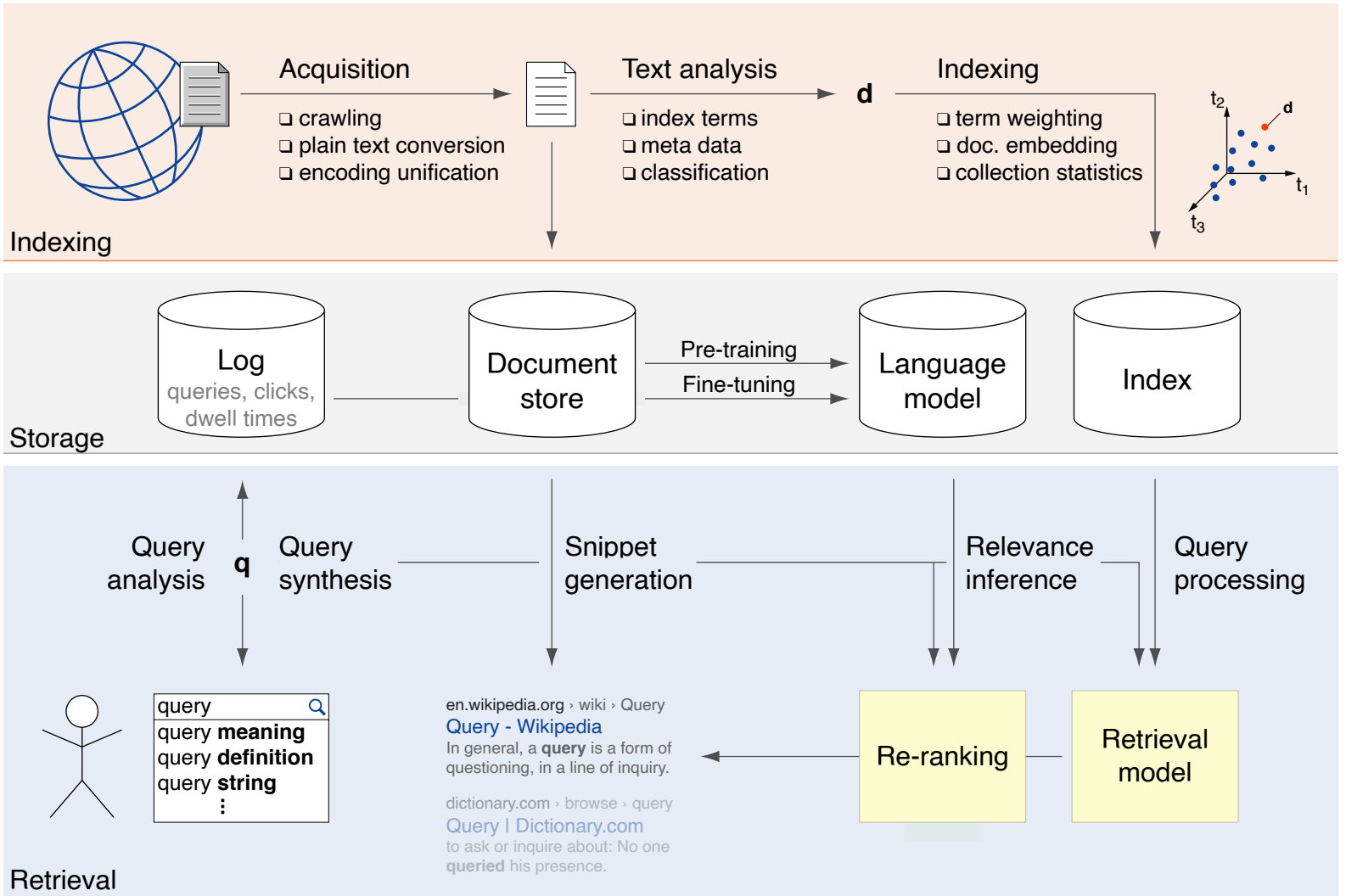

Karaoke Version

© Merker/Hagen/Potthast/Stein 2024

Architecture of a Search Engine

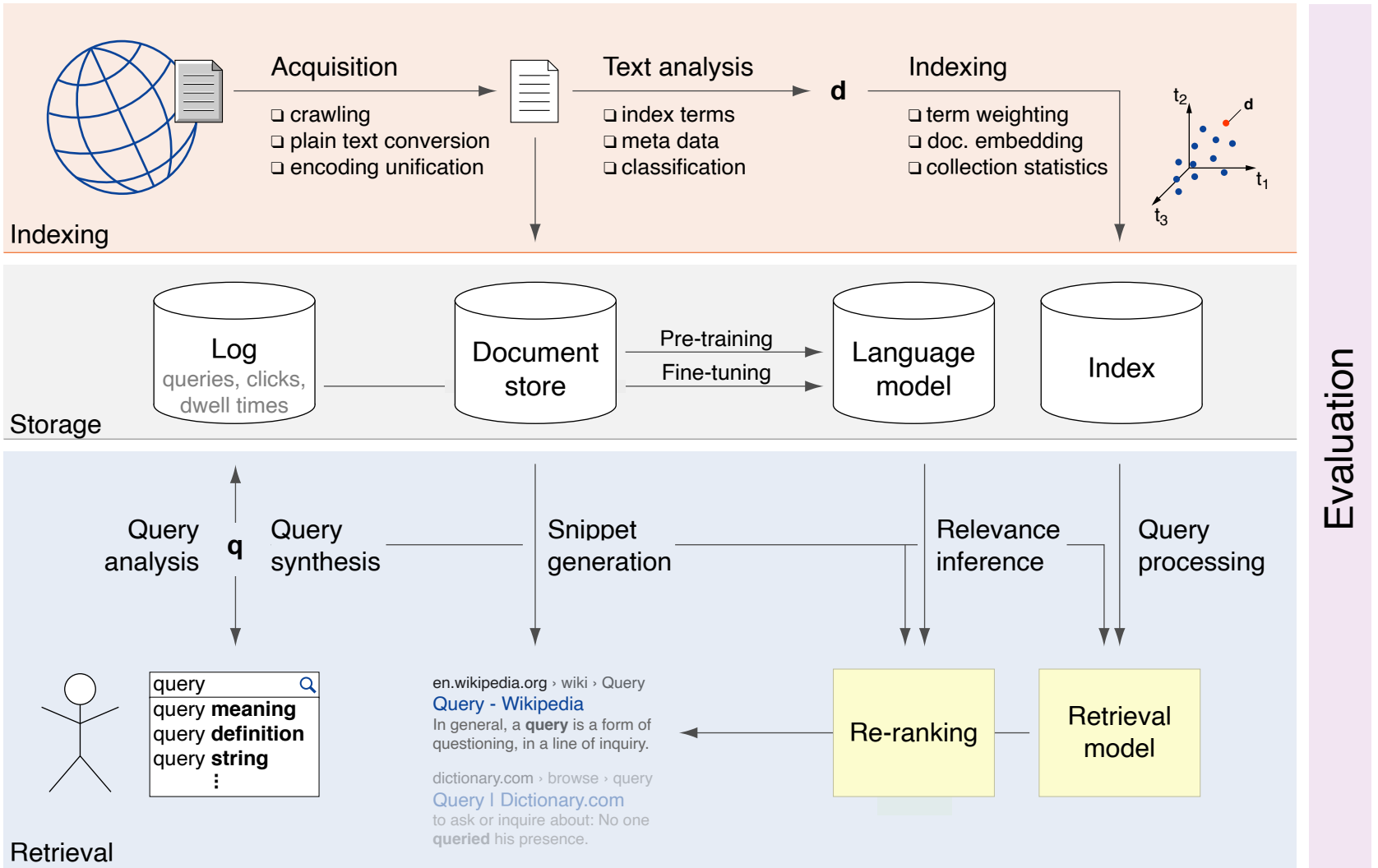

Karaoke Version

© Merker/Hagen/Potthast/Stein 2024

Pooling

Exercise

Given the following three rankings:

System	Document at rank									
	1	2	3	4	5	6	7	8	9	10
A	d_1	d_2	d_3	d_4	d_5	d_6	d_7	d_8	d_9	d_{10}
B	d_{12}	d_4	d_6	d_8	d_{10}	d_{11}	d_3	d_5	d_7	d_9
C	d_{10}	d_8	d_9	d_{17}	d_{16}	d_{14}	d_{15}	d_{13}	d_{12}	d_{11}

© Merker/Hagen/Potthast/Stein 2024

Pooling

Exercise

Given the following three rankings:

System	Document at rank									
	1	2	3	4	5	6	7	8	9	10
A	d_1	d_2	d_3	d_4	d_5	d_6	d_7	d_8	d_9	d_{10}
B	d_{12}	d_4	d_6	d_8	d_{10}	d_{11}	d_3	d_5	d_7	d_9
C	d_{10}	d_8	d_9	d_{17}	d_{16}	d_{14}	d_{15}	d_{13}	d_{12}	d_{11}

Which documents will end up in a top-5 pooling?

© Merker/Hagen/Potthast/Stein 2024

Pooling

Exercise

Given the following three rankings:

System	Document at rank									
	1	2	3	4	5	6	7	8	9	10
A	d_1	d_2	d_3	d_4	d_5	d_6	d_7	d_8	d_9	d_{10}
B	d_{12}	d_4	d_6	d_8	d_{10}	d_{11}	d_3	d_5	d_7	d_9
C	d_{10}	d_8	d_9	d_{17}	d_{16}	d_{14}	d_{15}	d_{13}	d_{12}	d_{11}

Which documents will end up in a top-5 pooling?

Which documents will end up in a top-7 pooling?

© Merker/Hagen/Potthast/Stein 2024

Precision–Recall Curve

Exercise

Given the following two rankings:

System	Topic	Relevance at rank									
		1	2	3	4	5	6	7	8	9	10
D	t_1	👍	👎	👍	👍	👎	👍	👎	👎	👎	👍
D	t_2	👎	👎	👍	👍	👎	👎	👍	👍	👎	👍
E	t_1	👎	👍	👍	👎	👍	👍	👍	👎	👎	👎
E	t_2	👍	👎	👍	👍	👎	👎	👎	👍	👍	👎

© Merker/Hagen/Potthast/Stein 2024

Precision–Recall Curve

Exercise

Given the following two rankings:

System	Topic	Relevance at rank									
		1	2	3	4	5	6	7	8	9	10
D	t_1	👍	👎	👍	👍	👎	👍	👎	👎	👎	👍
D	t_2	👎	👎	👍	👍	👎	👎	👍	👍	👎	👍
E	t_1	👎	👍	👍	👎	👍	👍	👍	👎	👎	👎
E	t_2	👍	👎	👍	👍	👎	👎	👎	👍	👍	👎

Draw the precision–recall curves?

© Merker/Hagen/Potthast/Stein 2024

Next Steps

Assignment

- Exercise sheet on Moodle
- Create a GitHub account for the next stage (building an IR system)
- Check TIRA login (handed out this week, report if it does not work)

© Merker/Hagen/Potthast/Stein 2024

Q&A

Any questions?

© Merker/Hagen/Potthast/Stein 2024